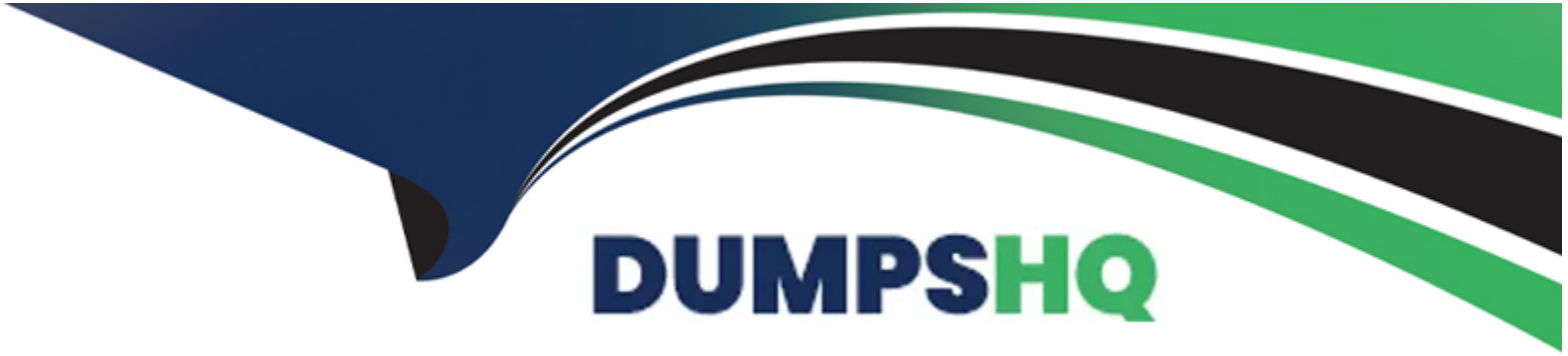

Free Questions for QV12BA by dumpshq

Shared by England on 24-05-2024

For More Free Questions and Preparation Resources

Check the Links on Last Page

Question 1

Question Type: MultipleChoice

Which three options can be used to change the background on a bar chart? (Select three)

Options:

A- Color

B- Image

C- Multicolored

D- Dynamic Image

E- Persistent Colors

Answer:

A, B, C

Question 2

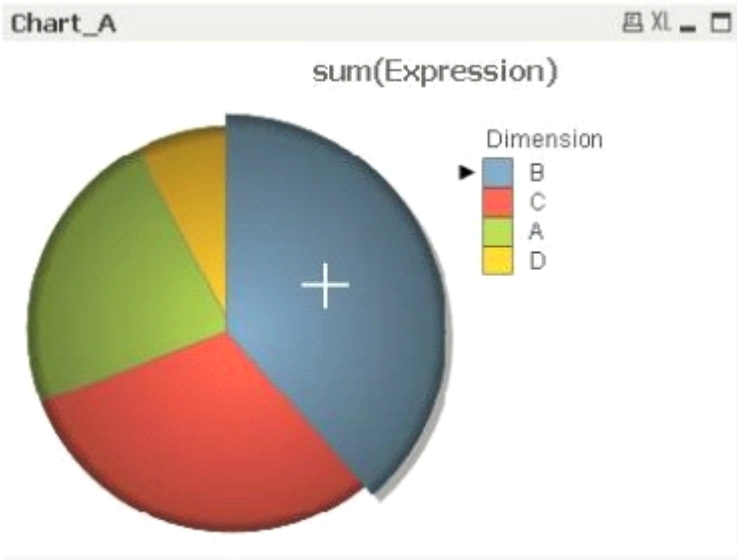

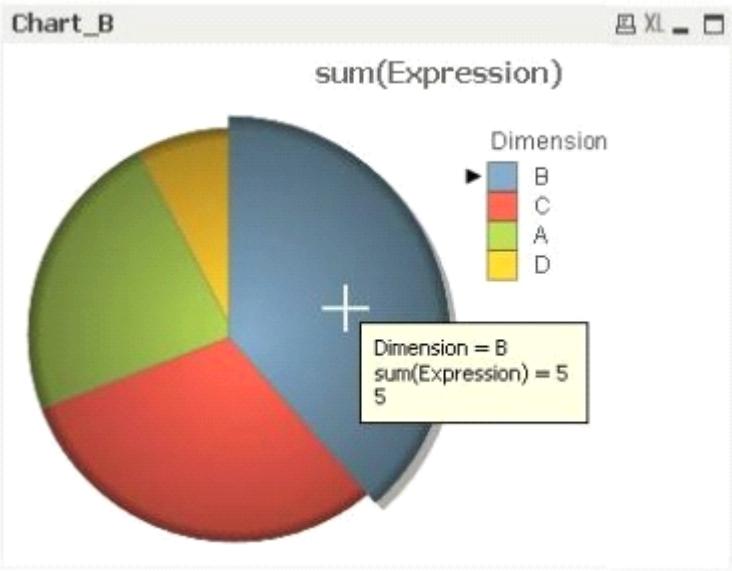

Question Type: MultipleChoice

Refer to the exhibits.

A business analyst needs to modify Chart_A so that it looks like Chart_B when users hover a mouse over it.

Which two actions should the business analyst take to meet this requirement? (Select two.)

Options:

A- In the Dimensions tab, check Show All Values

B- In the Expressions tab, check Text as Pop-up

C- In the Presentation tab, check Pop-up Labels

D- In the Expressions tab, check Values on Data Points

E- In the Presentation tab, check Show Numbers in Legend

Answer:

C, D

Question 3

Question Type: MultipleChoice

A business analyst needs to visualize the sales of products by product category, product sub-category, and product name. The analyst would like to see the relative sales by product hierarchy without using a drill-down dimension.

Which chart type should the analyst use?

Options:

A- Grid chart

B- Block chart

C- Combo chart

D- Radar chart

Answer:

A

Question 4

Question Type: MultipleChoice

An Invoices table has a DaysOverdue field A chart is required to analyze overdue invoices in 30 day intervals Which function should a business analyst use to meet this requirement?

Options:

A- Aggr (DaysOverdue,30)

B- Class(DaysOverdue, 30)

C- GroupBy(DaysOverdue,30)

D- IntervalMatch(DaysOverdue,30)

Answer:

B

Question 5

Question Type: MultipleChoice

Which is the most appropriate object to display a picture and launch an external task?

Options:

A- Text object

B- Image object

C- Container object

D- Extension object

Answer:

D

Question 6

Question Type: MultipleChoice

A customer needs to measure sales by assigned sales representative

All previous and current sales representative assignments must be included so that sales representatives receive credit for sales activities on both previous and current sales.

Which type of dimension is described by the sales representative assigned to the client?

Options:

A- Composite dimension

B- Slowly changing dimension

C- Historical lookup dimension

D- Interval matching dimension

Answer:

C

Question 7

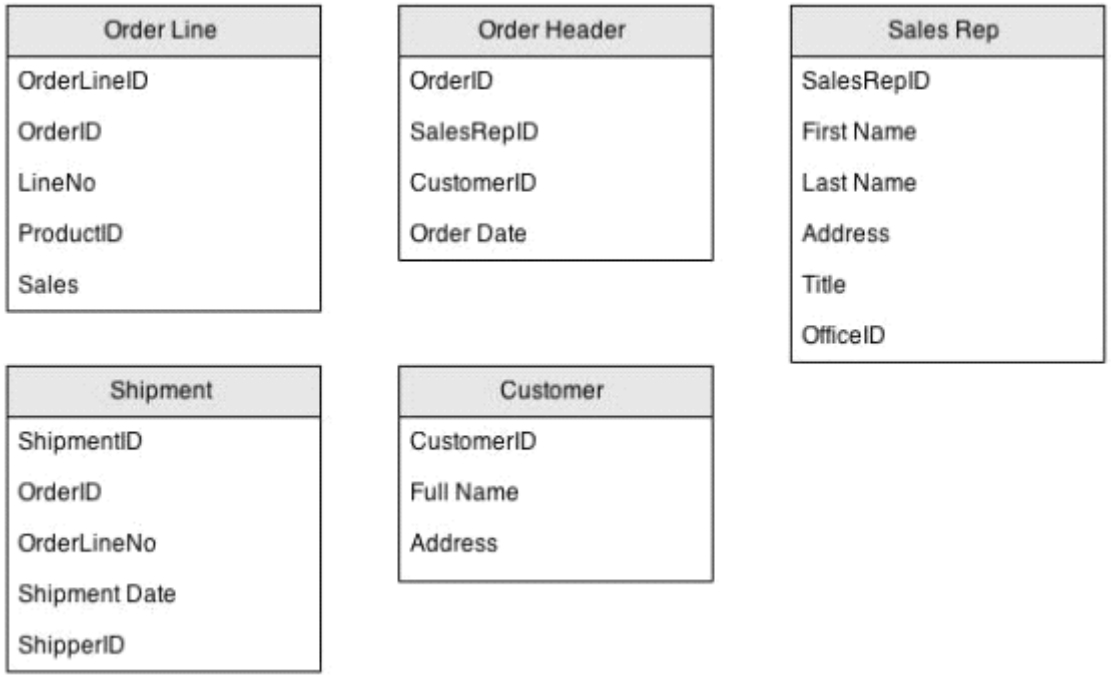

Question Type: MultipleChoice

Refer to the exhibit.

A data architect loads the tables into OlikView without making any modifications What can the data architect detect in the table viewer after the load process?

Options:

A- One circular reference

B- Two circular references

C- One circular reference and one synthetic key

D- Two circular references and one synthetic key

Answer:

B

Question 8

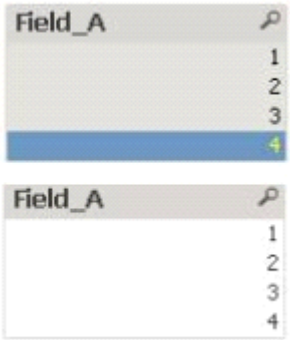

Question Type: MultipleChoice

Refer to the exhibits.

A business analyst creates a button to change the list box on the top into the list box on the bottom

Which actions are configured to make the changes?

Options:

A- Clear Field then Unlock Field

B- Unlock Field, then Clear Field

C- Clear Field then Dynamic Update

D- Dynamic Update then Clear Field

Answer:

B

Question 9

Question Type: MultipleChoice

A business analyst creates a document with sales data for different regions, products, and salespeople. The analyst needs to create an object that will show the percentage of the total sales when one or more values are selected.

Which two objects can the analyst use to meet these requirements? (Select two.)

Options:

A- Text box

B- Table box

C- Gauge chart

D- Mekko chart

E- Statistics box

Answer:

A, B

Question 10

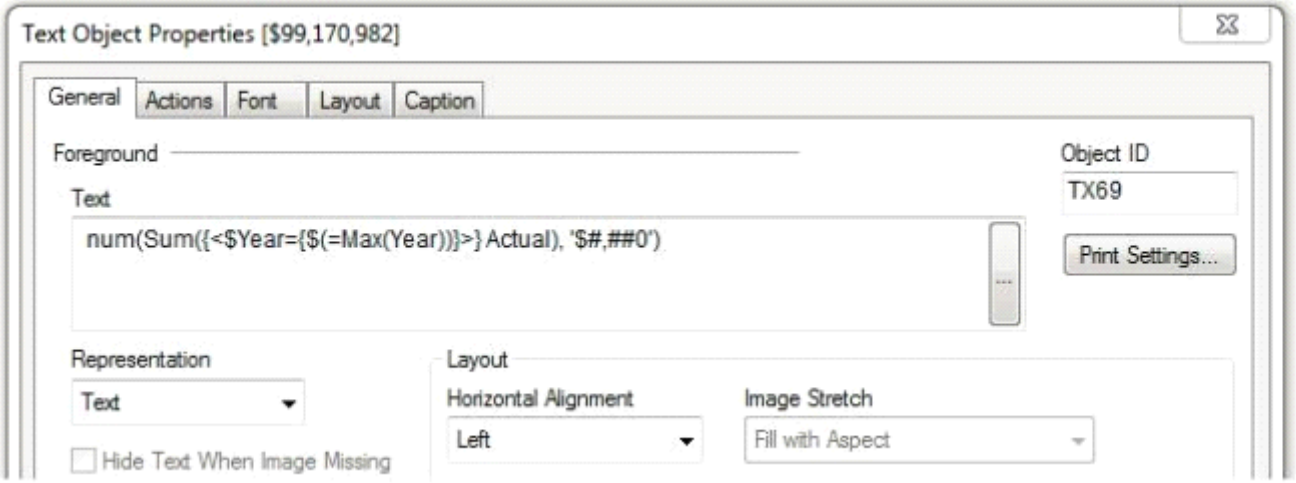

Question Type: MultipleChoice

Refer to the exhibit

A business analyst needs to present the actual sales of the current year in a KPI on a dashboard. The expression in the Text field is NOT working

Which two changes will correct the expression? (Select two)

Options:

A- Remove the $ sign before Year

B- Remove the $ sign between {and (

C- Add single quotes around the whole expression

D- Change Representation from Text to Expression

E- Add a = sign at the beginning of the expression

Answer:

A, B

To Get Premium Files for QV12BA Visit

https://www.p2pexams.com/products/qv12ba

For More Free Questions Visit

https://www.p2pexams.com/qlik/pdf/qv12ba

20%
DISCOUNT